WHAT FRACTION OF THE ANIMALS ARE...?

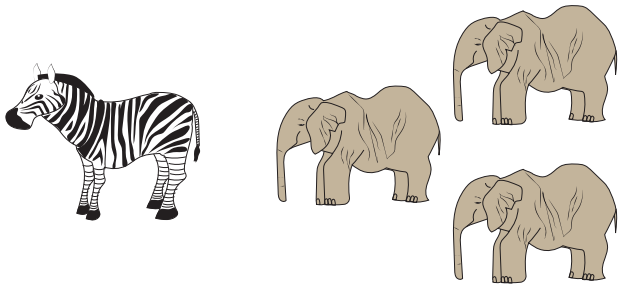

WHAT FRACTION OF THE ANIMALS ARE ZEBRAS? _____

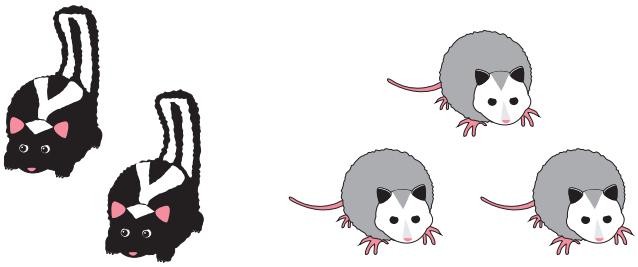

WHAT FRACTION OF THE ANIMALS ARE SKUNKS? _____

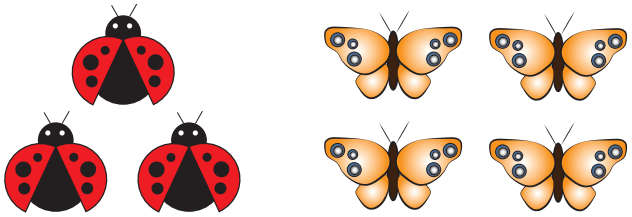

WHAT FRACTION OF THE ANIMALS ARE LADYBUGS? _____

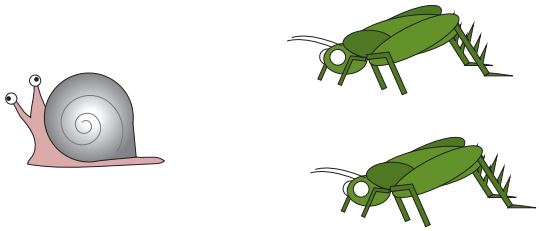

WHAT FRACTION OF THE ANIMALS ARE SNAILS? _____

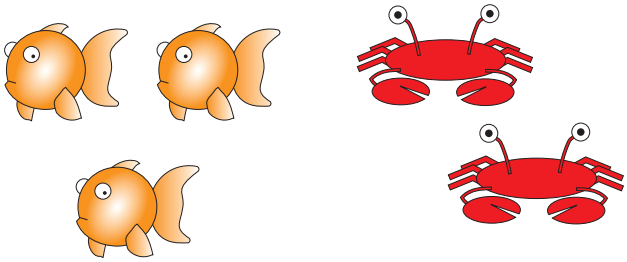

WHAT FRACTION OF THE ANIMALS ARE FISH? _____

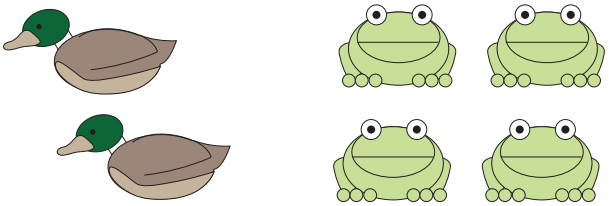

WHAT FRACTION OF THE ANIMALS ARE DUCKS? _____

MOMATH
NATIONAL MUSEUM OF MATHEMATICS
momath.org