DETERMINE THE TOTAL VALUE OF THE COINS

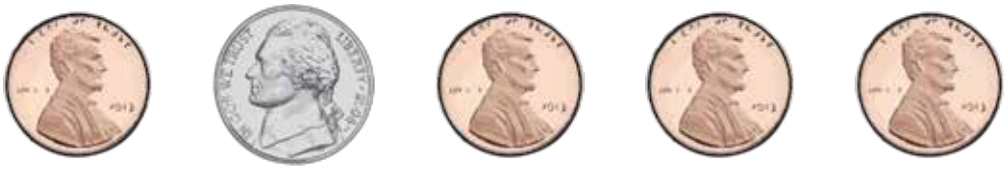

_____ + _____ + _____ + _____ + _____ = _____

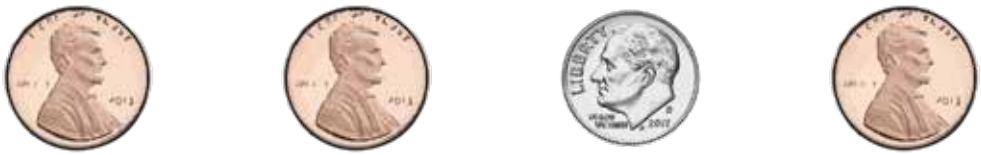

_____ + _____ + _____ + _____ = _____

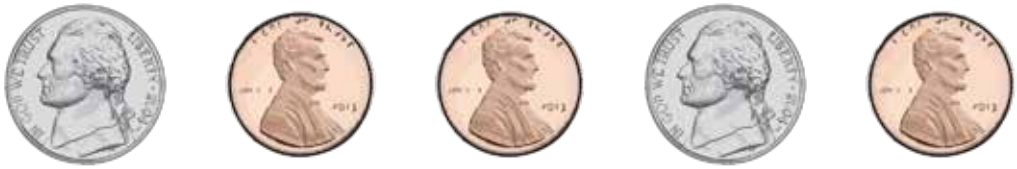

_____ + _____ + _____ + _____ + _____ = _____

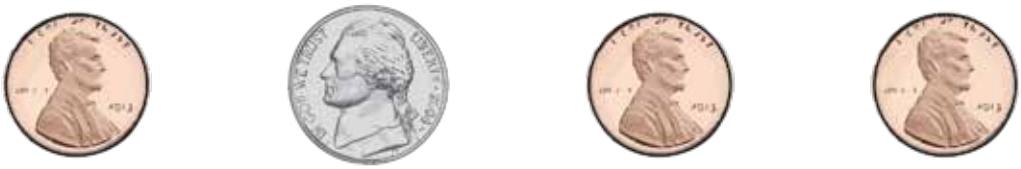

_____ + _____ + _____ + _____ = _____

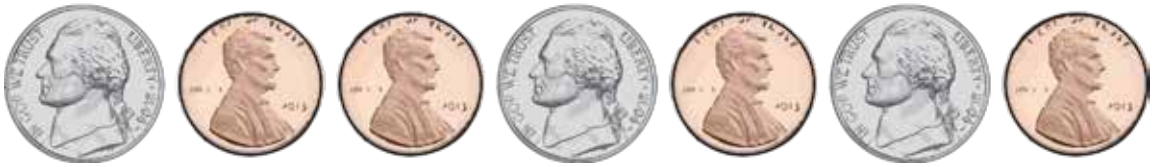

_____ + _____ + _____ + _____ + _____ + _____ + _____ = _____

MO MATH

NATIONAL MUSEUM OF MATHEMATICS

momath.org